Draw pictograms (2, 5 and 10)

1

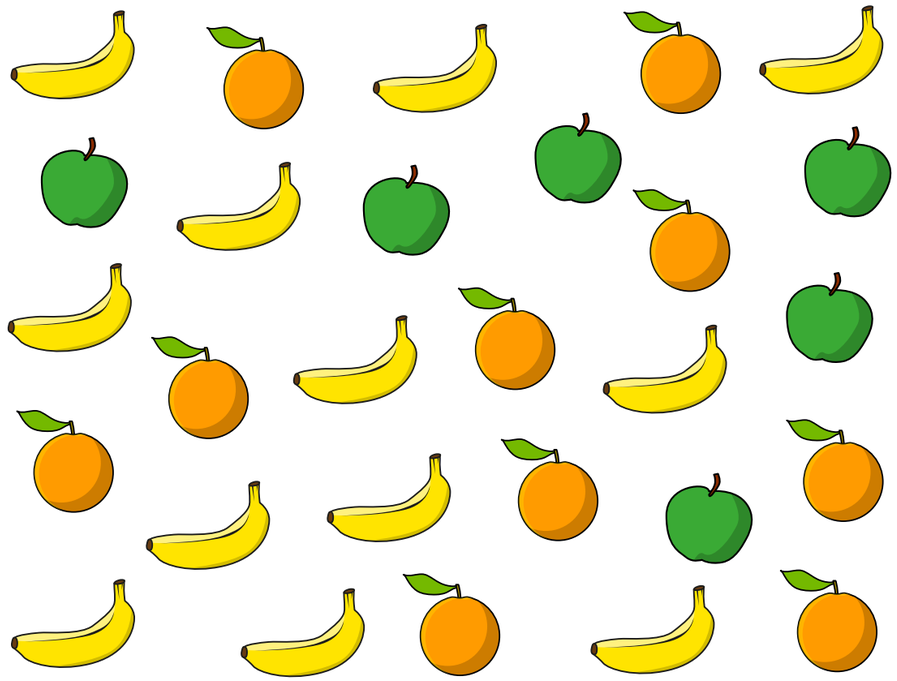

Here is some fruit.

a) Complete the tally chart.

Fruit	Tally	Total
Apples		
Oranges		
Bananas		

b)

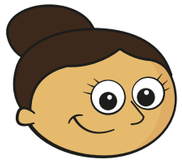

I will use a circle for each piece of fruit.

Draw Dora's pictogram.

Key

= 1 piece of fruit

Fruit	
Apples	
Oranges	
Bananas	

c)

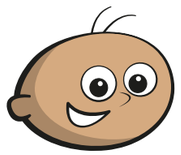

I will use a circle for every 2 pieces of fruit.

Draw Tommy's pictogram.

Key

= 2 pieces of fruit

Fruit	
Apples	
Oranges	
Bananas	

d) Whose pictogram do you prefer? Why?

© White Rose Maths 2019

2 Class 2 vote for whether they would like to play tennis, football or netball.

The tally chart shows the votes.

Sport	Tally	Total
Tennis	卌	5
Football	卌 卌 卌 卌	20
Netball	卌 卌	10

a) Complete the pictogram.

Sport	
Tennis	
Football	
Netball	

Key

= 5 votes

b) Complete the pictogram.

Sport	
Tennis	
Football	
Netball	

Key

= 10 votes

3 The tally chart shows the weather for 55 days.

Weather	Tally
Sun	卌 卌 卌 卌 卌 卌
Cloud	卌 卌
Rain	卌 卌 卌

a) Draw a pictogram to show this information

Choose your own key.

Weather	

Key

_____

b) Compare pictograms with a partner.

What is the same? What is different?

© White Rose Maths 2019