Bar charts

1

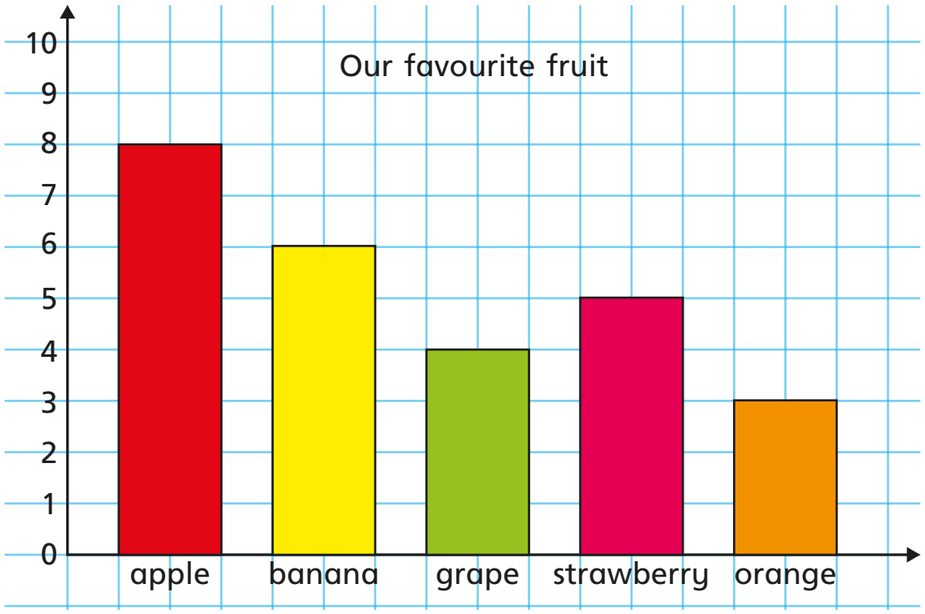

All the children in Class 3 choose their favourite fruit.

The bar chart shows the results.

Use the bar chart to answer the questions.

a) What is the most popular fruit? _____

b) How can you tell just by looking?

_____

c) What is the least popular fruit? _____

d) How many more children like apples best than like grapes best? ☐

e) How many children are there in Class 3? ☐

2 Some children are asked how they get to school.

The tally chart shows the results.

Method	Tally	Total
Walk	𝍸 𝍸 ||||	
Bike	|||	
Car	𝍸 |||	
Bus	𝍸 ||	

a) Complete the chart.

b)

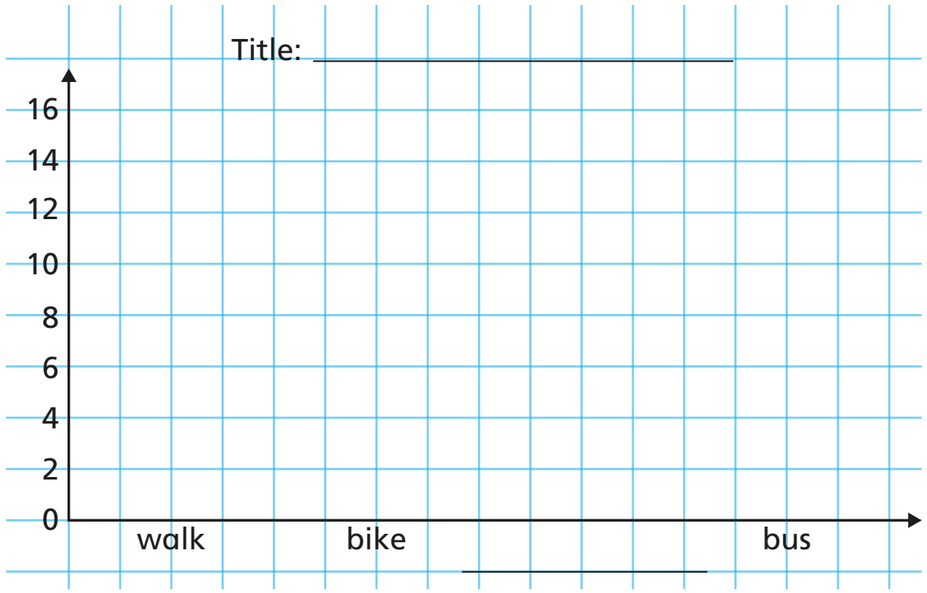

Draw a bar chart to represent the data.

c) Which chart do you prefer? Tick your answer.

tally chart ☐ bar chart ☐

What are your reasons?

© White Rose Maths 2019

3

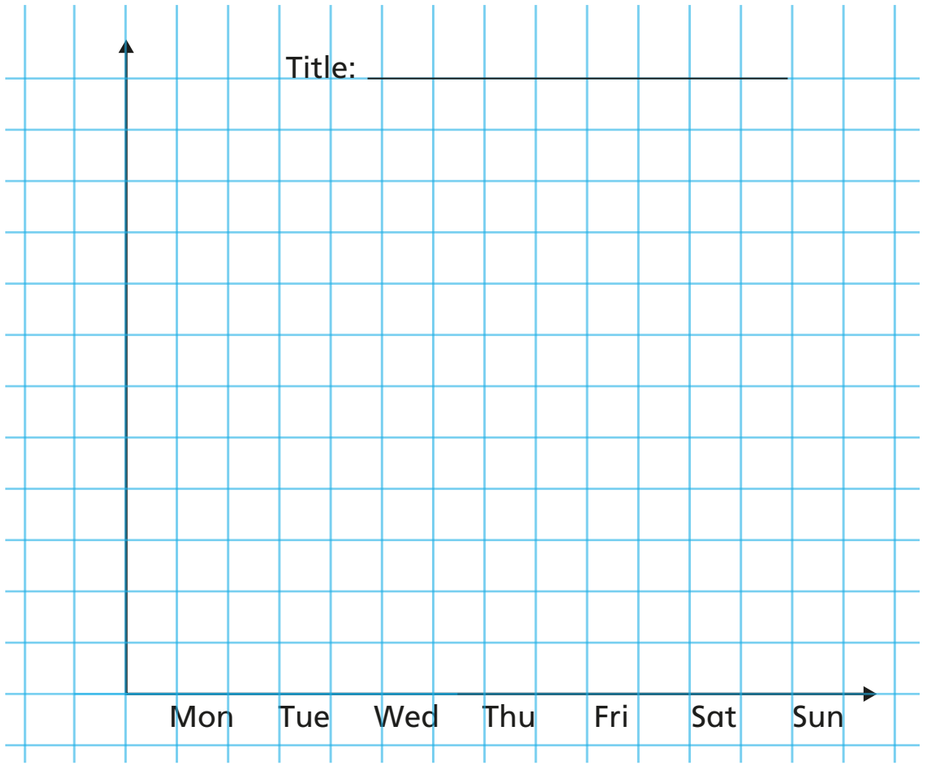

The pictogram shows the number of ice creams sold each day.

Day	Number of ice creams sold
Monday	
Tuesday	
Wednesday	
Thursday	
Friday	
Saturday	
Sunday	

Key = 5 ice creams

Draw a bar chart to represent this data.

4 The bar charts show the number of gold medals won by some countries in the Summer and Winter Olympics.

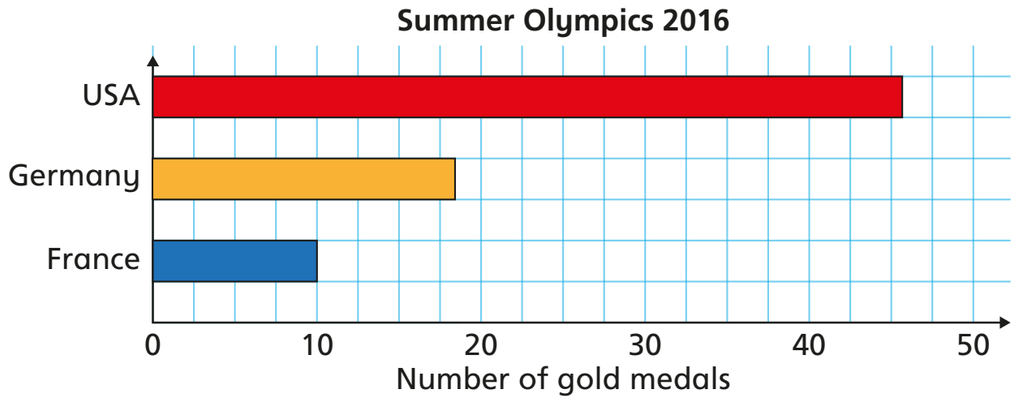

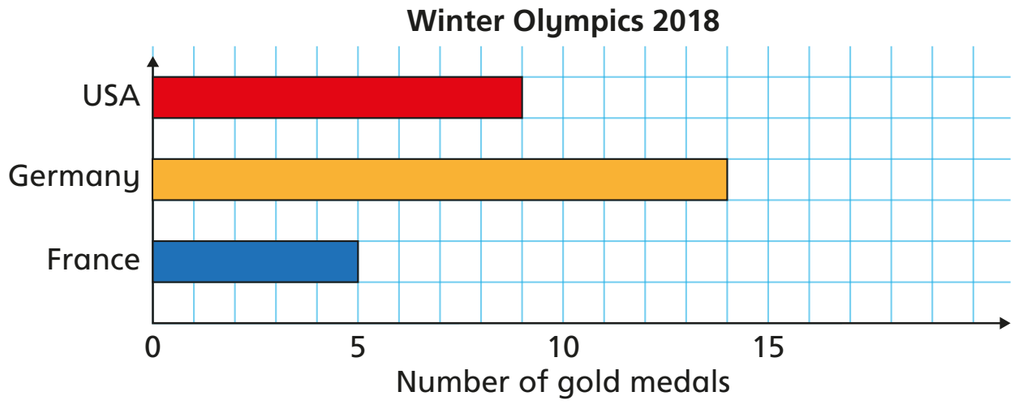

a)

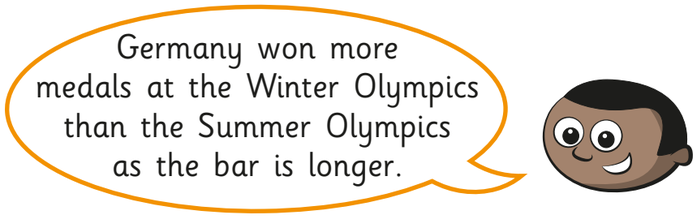

Is Mo correct? _____

How do you know?

b) Which country won the most medals in total?

_____

© White Rose Maths 2019