Recognise and describe 2D shapes

1

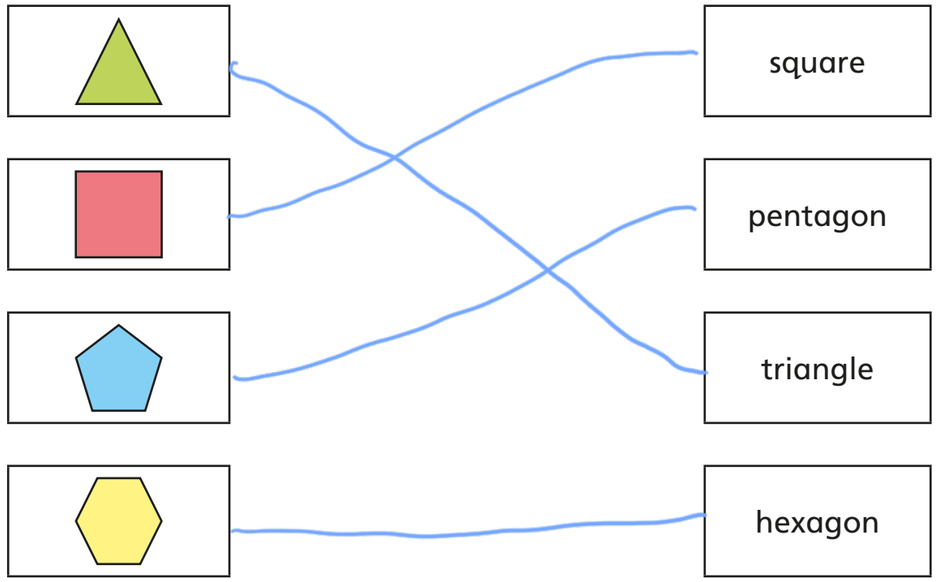

Match the shapes to the labels.

2 Use the words to label the shapes.

rectangle | hexagon | circle | triangle | pentagon

a) 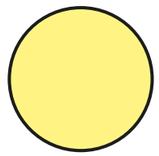

circle

c) 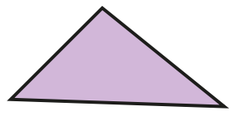

triangle

b) 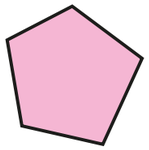

pentagon

d) 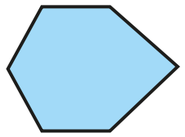

hexagon

3 Dora and Ron each have a shape.

a) 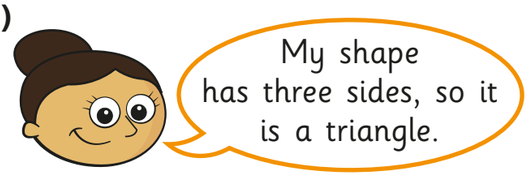

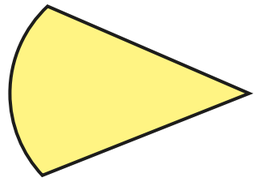

Why is Dora incorrect?

A triangle has three straight sides. This shape has two straight sides and one curved.

b) 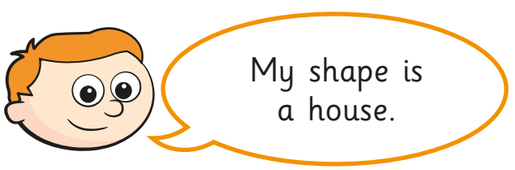

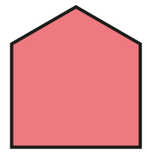

Why might Ron think that? Talk to a partner.

What is the mathematical name for Ron's shape?

pentagon

4 Here are some shapes.

a)

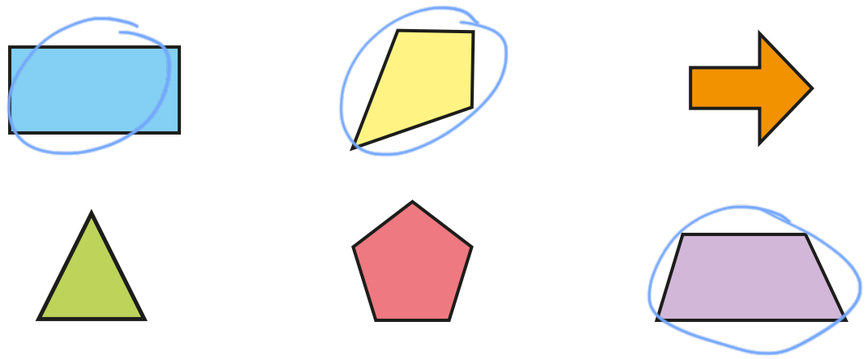

Circle all the quadrilaterals.

© White Rose Maths 2020

b)

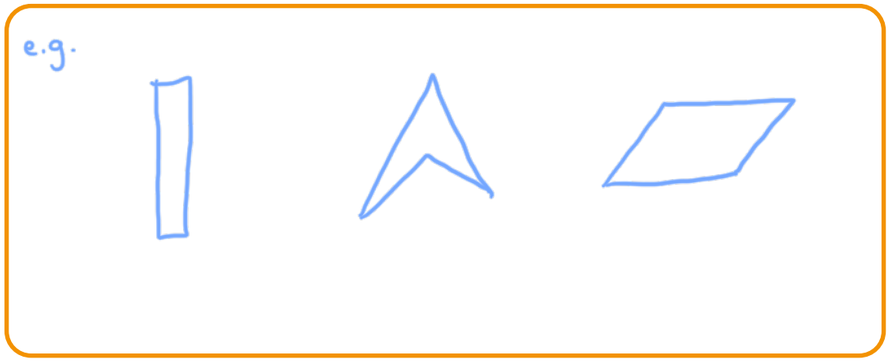

Draw three more quadrilaterals.

What do you notice about all the shapes you have drawn?

c)

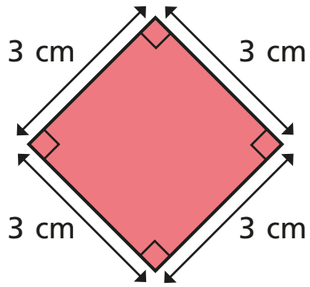

Is this shape a square?

Circle your answer. **yes** **no**

Compare answers with a partner.

5

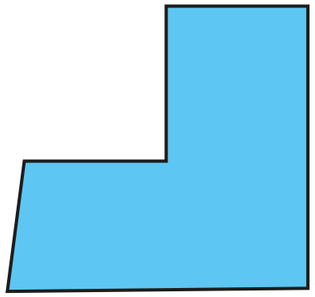

This shape is a hexagon.

Why is it a hexagon?

It has 6 sides.

6 What is the name of each shape?

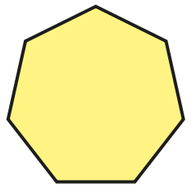

heptagon

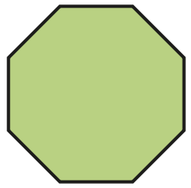

octagon

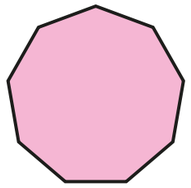

nonagon

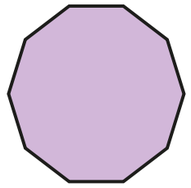

decagon

How do you know? Talk about it with a partner.

7

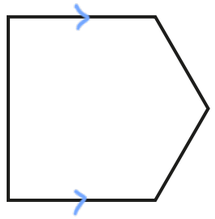

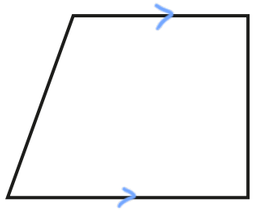

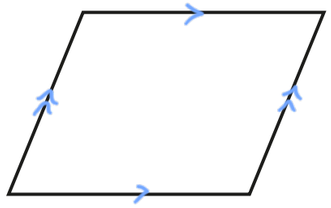

Each shape has at least one pair of parallel sides.

Draw on the shapes to show the parallel sides.

© White Rose Maths 2020